*Name*_____

Draw the correct symbols next to the hamburgers in the picture below.

1. Treble Clef
2. Bass Clef
3. Fermata
4. Half note
5. piano
6. crescendo

1.

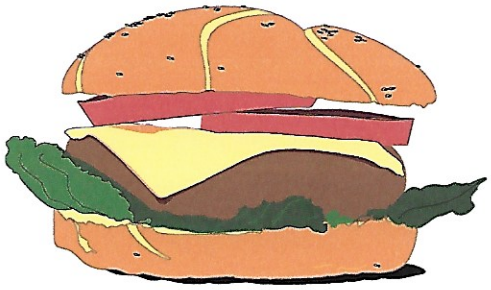

2.

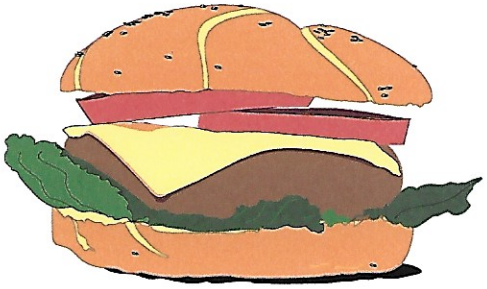

3.

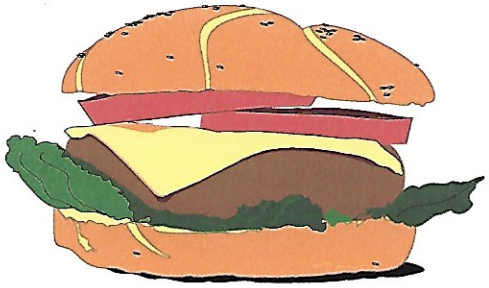

4.

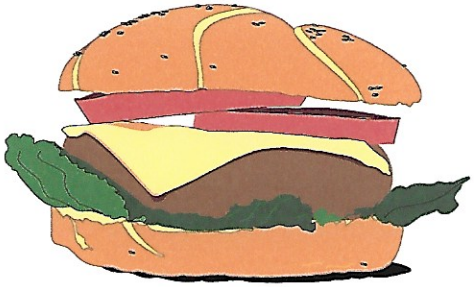

5.

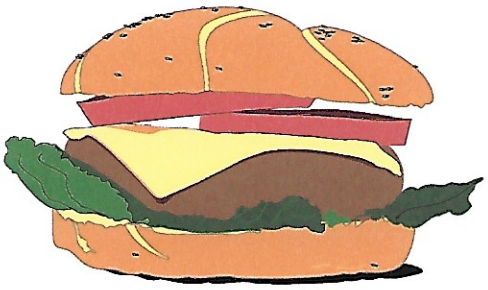

6.

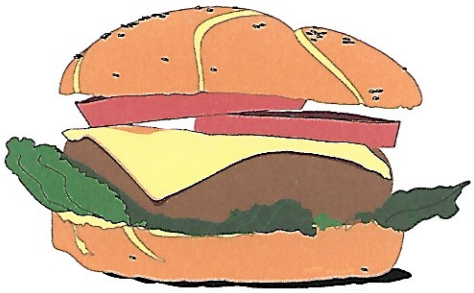

Worksheets
PIANO by LESSONS
CATHY CRAWLEY®